# Multiply 4-digits by 2-digits – basic practice

**1** Complete the calculations.

**a)**

| | | | | | | |
|---|---|---|---|---|---|---|
| | | 2 | 4 | 3 | 3 | |
| × | | | | 1 | 2 | |
| | | 4 | 8 | 6 | 6 | |
| + | 2 | 4 | 3 | 3 | 0 | |
| | | | | | | |

(2,433 × ☐)

(2,433 × ☐)

**b)**

| | | | | | | |
|---|---|---|---|---|---|---|
| | | 2 | 4 | 3 | 3 | |
| × | | | | 1 | 7 | |
| | 1 | $7_3$ | $0_2$ | $3_2$ | 1 | |
| + | 2 | 4 | 3 | 3 | 0 | |
| | | | | | | |

(2,433 × ☐)

(2,433 × ☐)

**c)**

| | | | | | | |
|---|---|---|---|---|---|---|
| | | 2 | 4 | 3 | 3 | |
| × | | | | 3 | 1 | |
| | | 2 | 4 | 3 | 3 | |
| + | $7_1$ | 2 | 9 | 9 | 0 | |
| | | | | | | |

(☐ × ☐)

(☐ × ☐)

**2** Complete the multiplications.

**a)**

| | | | | | | |
|---|---|---|---|---|---|---|
| | | 1 | 3 | 4 | 5 | |
| × | | | | 2 | 5 | |
| | | | | | | |
| | | | | | | |
| | | | | | | |

(☐ × ☐)

(☐ × ☐)

**b)**

| | | | | | | |
|---|---|---|---|---|---|---|
| | | 5 | 0 | 1 | 2 | |
| × | | | | 1 | 9 | |
| | | | | | | |
| | | | | | | |
| | | | | | | |

(☐ × ☐)

(☐ × ☐)

**c)**

| | | | | | | |
|---|---|---|---|---|---|---|
| | | 2 | 7 | 0 | 8 | |
| × | | | | 3 | 4 | |
| | | | | | | |
| | | | | | | |
| | | | | | | |

(☐ × ☐)

(☐ × ☐)

© White Rose Maths 2020

**2** Complete the multiplications.

**a)**

| | | | | | | | |
|---|---|---|---|---|---|---|---|
| | | | | | | | |
| | | | 1 | 3 | 4 | 5 | |
| | × | | | | 2 | 5 | |
| | | | | | | | |
| | | | | | | | |
| | | | | | | | |
| | | | | | | | |

( ☐ × ☐ )

( ☐ × ☐ )

**b)**

| | | | | | | | |
|---|---|---|---|---|---|---|---|
| | | | | | | | |
| | | | 5 | 0 | 1 | 2 | |
| | × | | | | 1 | 9 | |
| | | | | | | | |
| | | | | | | | |
| | | | | | | | |
| | | | | | | | |

( ☐ × ☐ )

( ☐ × ☐ )

**c)**

| | | | | | | | |
|---|---|---|---|---|---|---|---|
| | | | | | | | |
| | | | 2 | 7 | 0 | 8 | |
| | × | | | | 3 | 4 | |
| | | | | | | | |
| | | | | | | | |
| | | | | | | | |
| | | | | | | | |

( ☐ × ☐ )

( ☐ × ☐ )

**3** Work out the multiplications.

**a)** 4,511 × 23

**b)** 5,037 × 15

**c)** 74 × 1,156

**d)** 8,001 × 26

**e)** 9,261 × 11

**f)** 49 × 3,860

**4** Find the product of 5,604 and 81

**5** A shop buys football shirts for £39 each and sells them for £49 each.

**a)** The shop buys 2,700 football shirts.

How much does it cost?

**b)** The shop sells all the football shirts.

How much profit does it make?

Could you have worked it out a different way?

**6** Calculate 9,999 × 99

Compare methods with a partner.

© White Rose Maths 2020